NAME _____ DATE _____

CAMPARING THE NUMBERS

Count the objects and fill in the number bond and place value chart. Complete the sentences to add the tens and ones.

1)

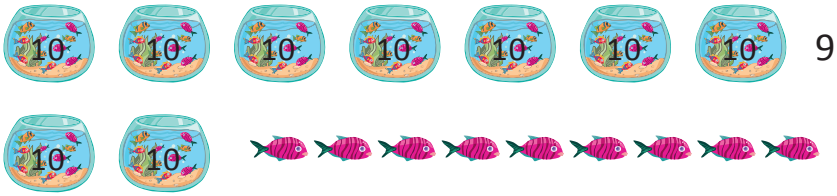

9 x 10 = 90

9 x 1 = 9

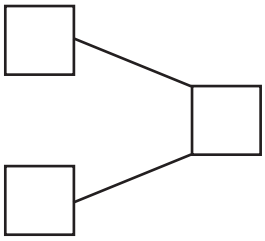

90 + 9 = ____.

How much 99 is more than 90 ? Ans: ____.

2)

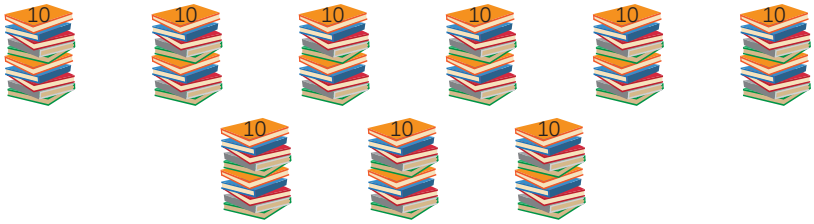

9 x 10 = 90

Tens	Ones

90 + 0 = ____.

How much 90 is more than 90 ? Ans: ____.

3)

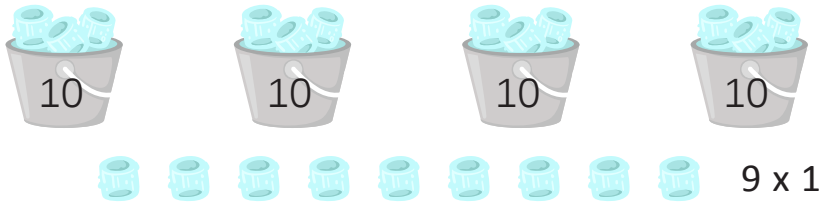

4 x 10 = 40

9 x 1 = 9

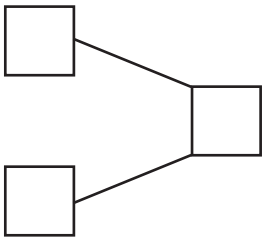

40 + 9 = ____.

How much 49 is more than 40 ? Ans: ____.

4)

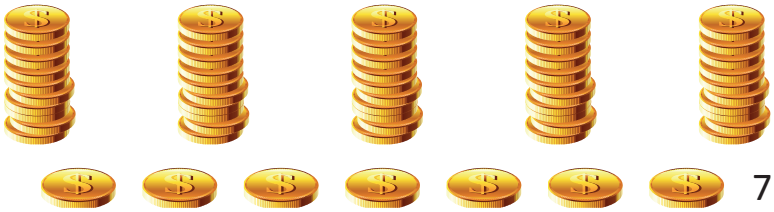

5 x 10 = 50

7 x 1 = 7

Tens	Ones

50 + 7 = ____.

How much 57 is more than 50 ? Ans: ____.

edubuzzkids.com © 2013. All Rights Reserved.